ANDERSON JUNIOR COLLEGE

JC2 H2 Geography
Preliminary Examination 2015

H2 Geography **9730/02**

Paper 2

INSERT

Monday 21 September 2015 8.00 am – 11.00 am 3 hours

INSTRUCTIONS TO CANDIDATES

This insert contains all the Figures referred to in the question paper.

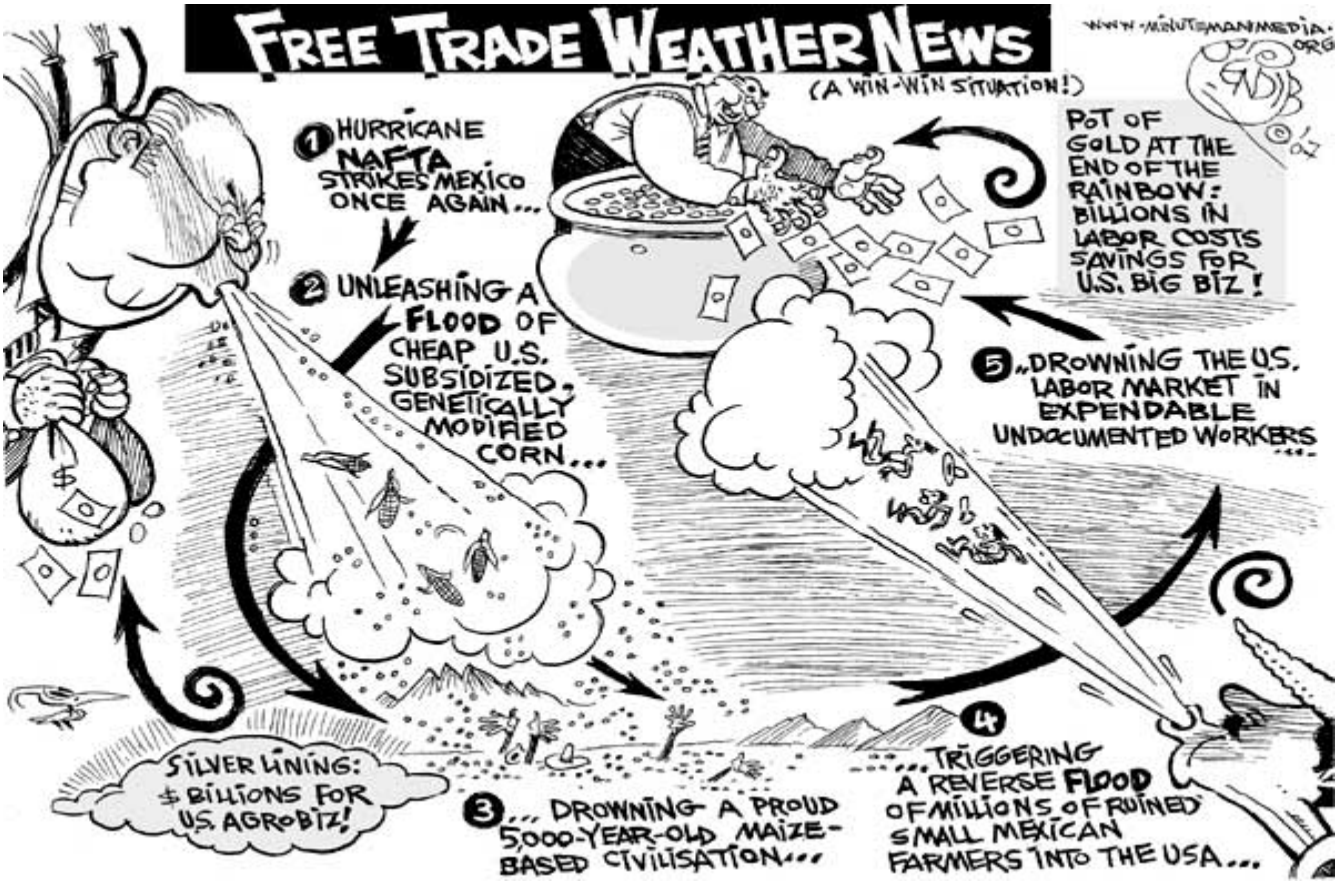

Fig. 1A for Question 1

Impacts that free trade and free trade agreements can have on Mexico and the United States

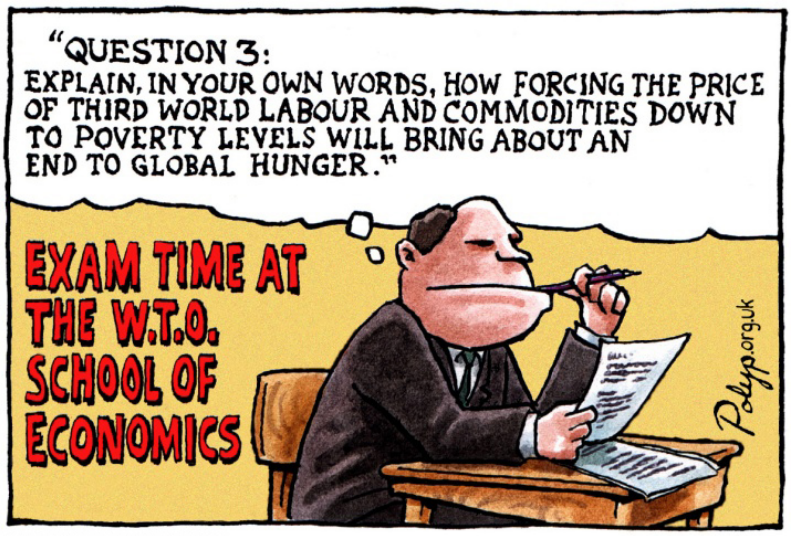

Fig. 1B for Question 1

Some of the considerations that international organisations may have pertaining to the alleviation of global problems

'MAKING THE GRADE'

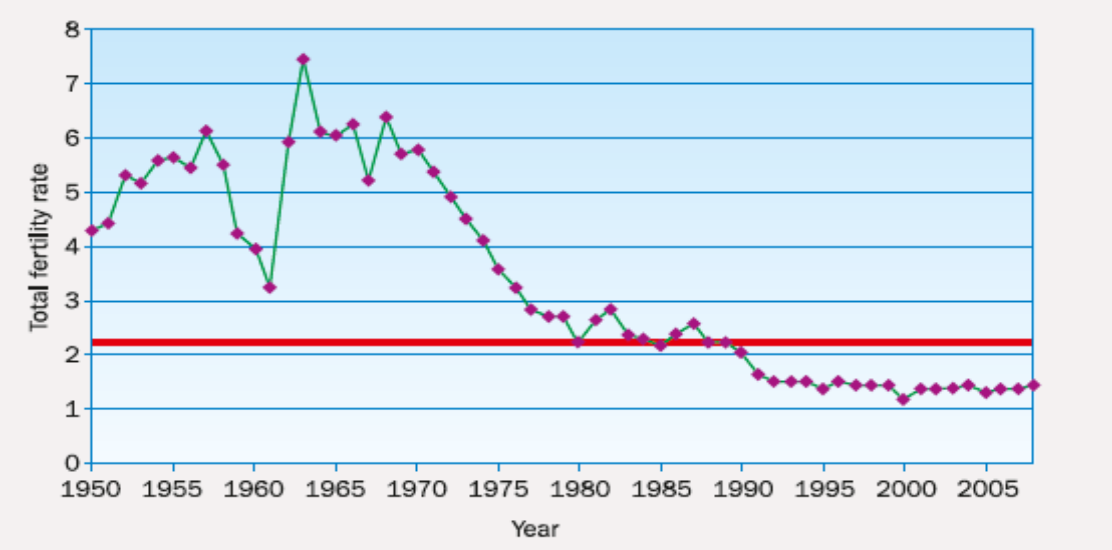

Fig. 2A for Question 2

China's total fertility rate from 1950 to 2008

Source: United Nations

*Note: red line shows replacement rate

Key Events:
1949: Mao Zedong took power
1959 – 1961: 'Great Leap Forward'
1970s: Introduction of birth control campaigns
1978: Deng Xiaoping took power
1979: Introduction of 'one child policy'

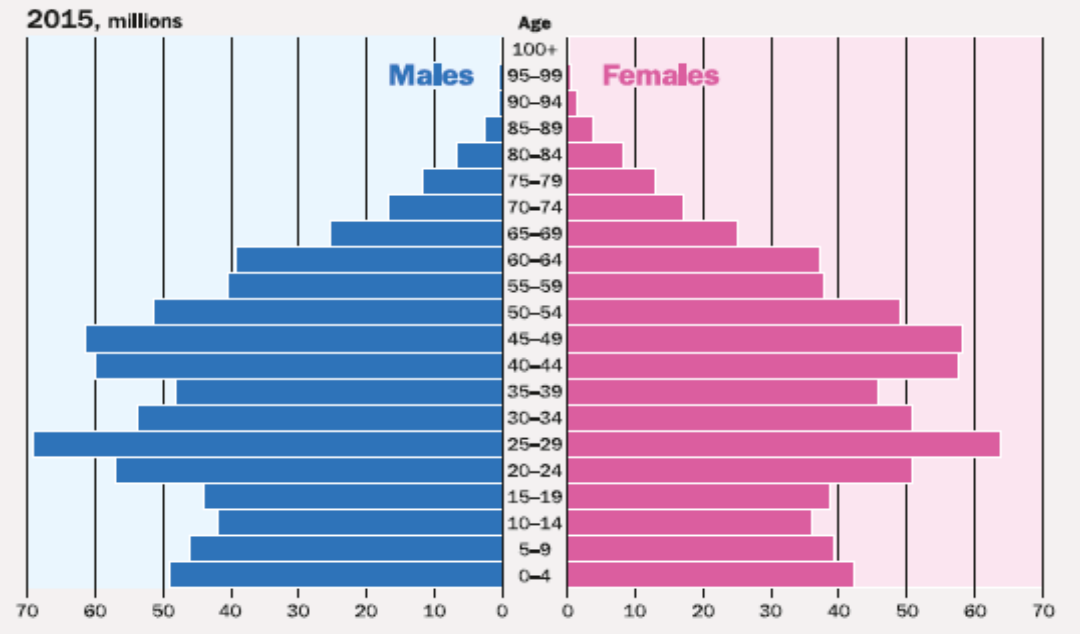

Fig. 2B for Question 2

China's population pyramid for 2015

Source: UN Dept of Economic and Social Affairs

Fig. 3A for Question 3

Distribution of countries with 100,000 inhabitants or more by % of their urban population; 1950, 1975, 2000 and 2030

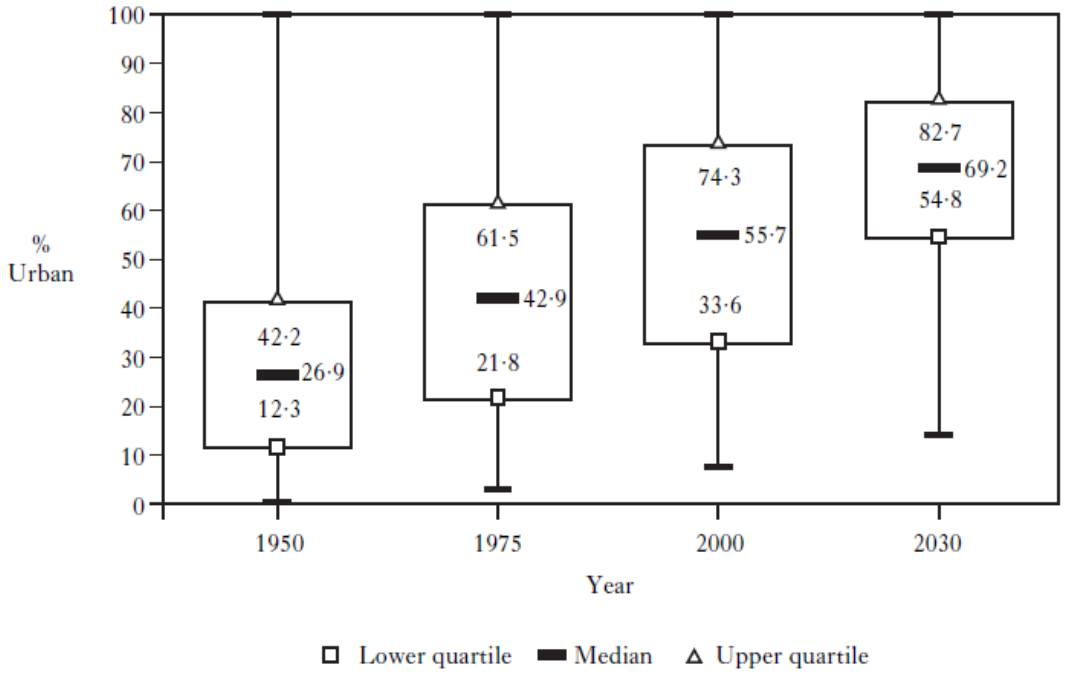

Fig. 3B for Question 3

Selected countries of the world: Urban population % 2000 and 2030

Country	% Urban Population in 2000	% Projected Urban Population by 2030
Australia	86.9	91.9
Canada	78.9	84.4
China	37.3	60.3
Denmark	85.1	89.1
India	26.4	40.7
Indonesia	44.1	68.9
Japan	65.4	73.7
Kenya	17.5	33.0
Mali	25.7	47.4
New Zealand	85.0	89.5
Nigeria	44.1	66.0
Norway	76.5	81.9
Poland	62.0	70.0
South Africa	57.7	71.3
United Kingdom	89.3	92.2

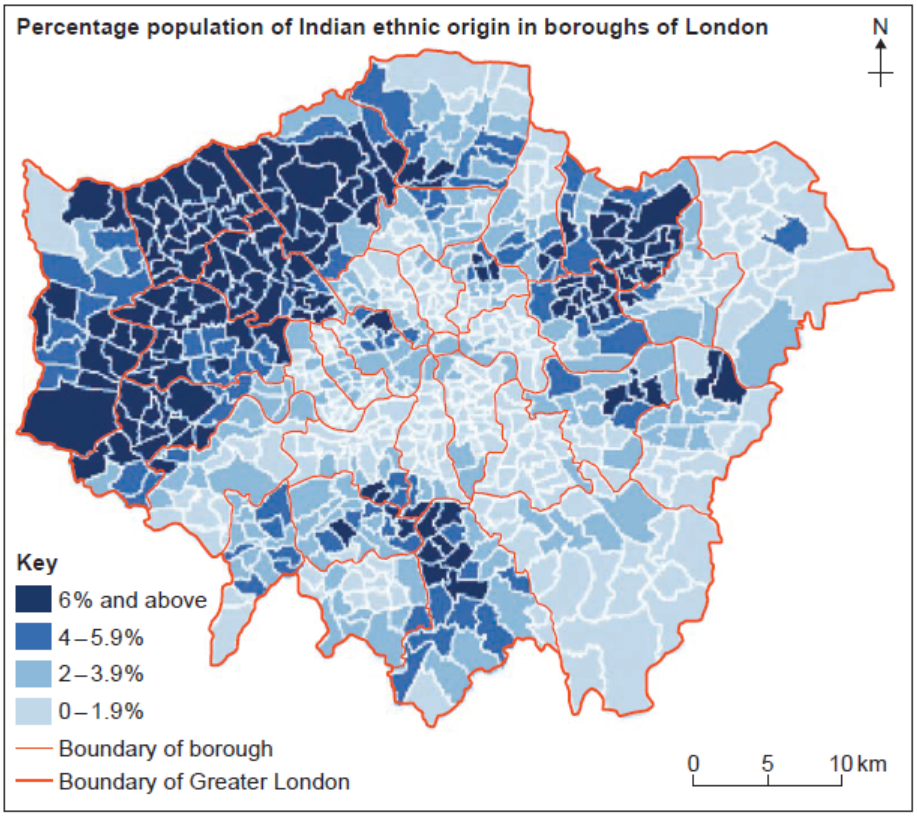

Fig. 4A for Question 4

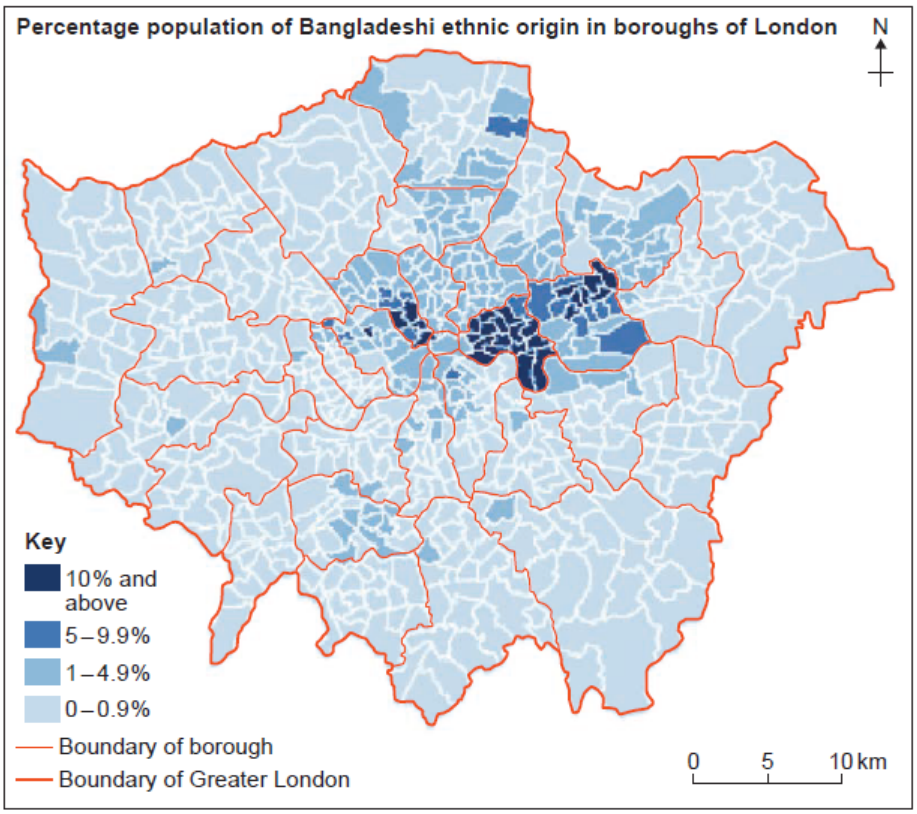

Fig. 4B for Question 4

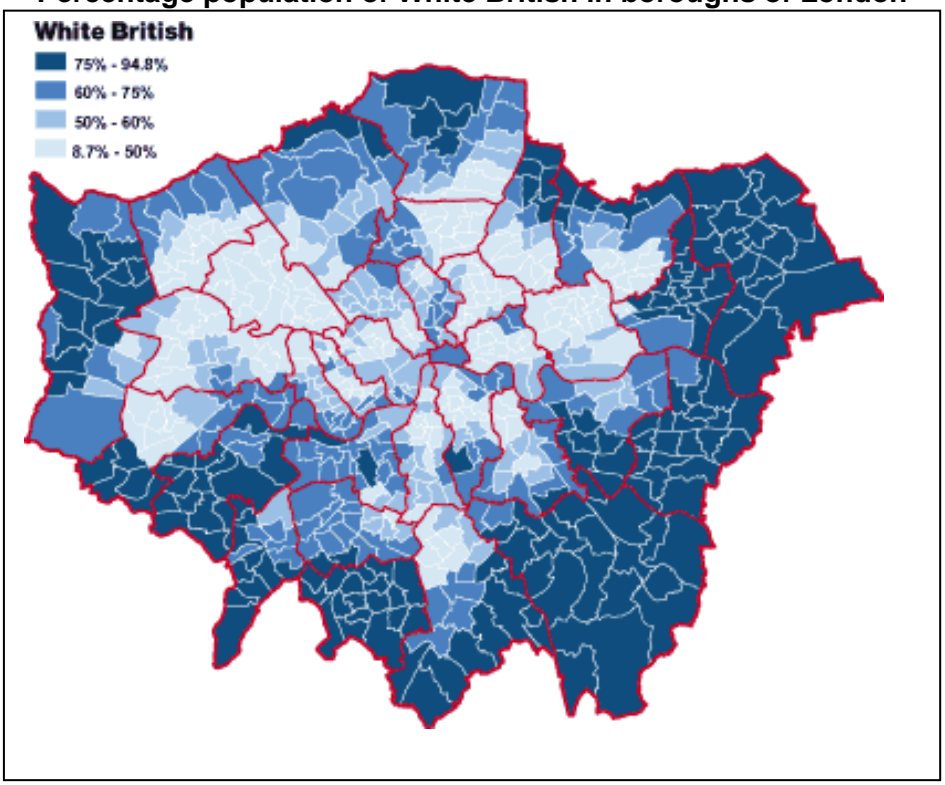

Fig. 4C for Question 4

Percentage population of White British in boroughs of London

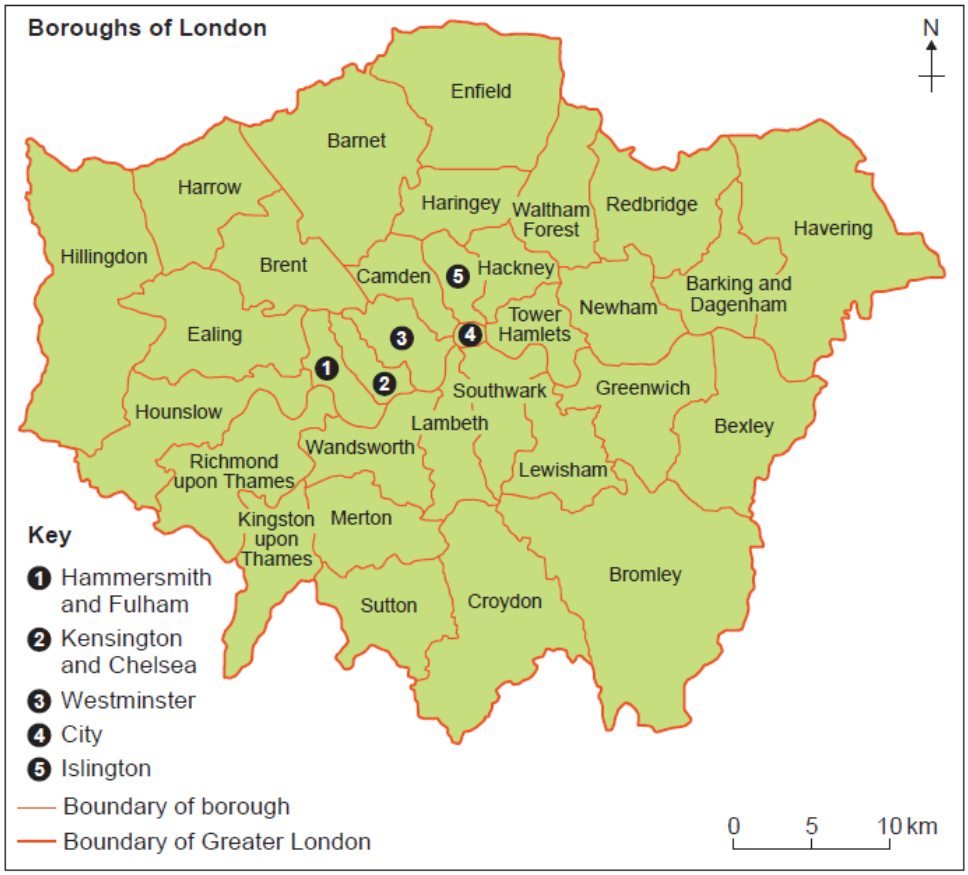

Fig. 4D for Question 4

Fig. 5 for Question 6 OR

HIV/AIDS awareness posters

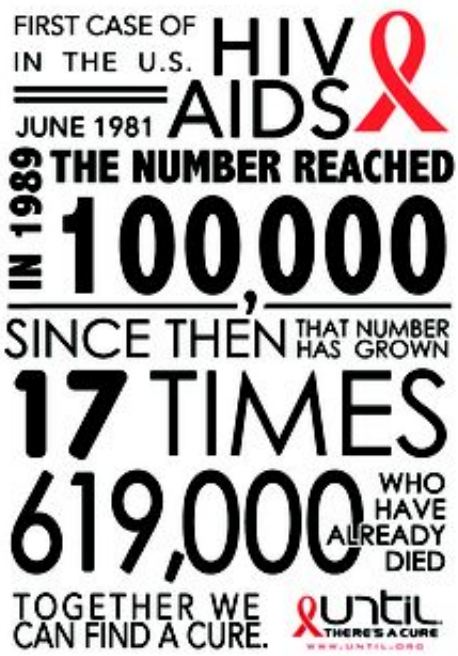

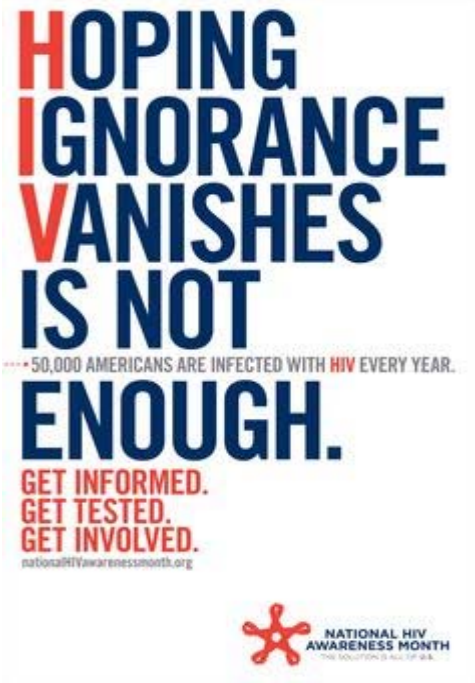